Fractions

Circle $\frac{4}{8}$

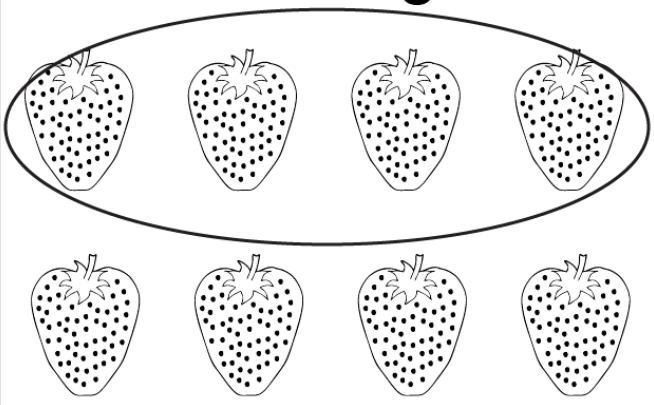

Circle $\frac{3}{5}$

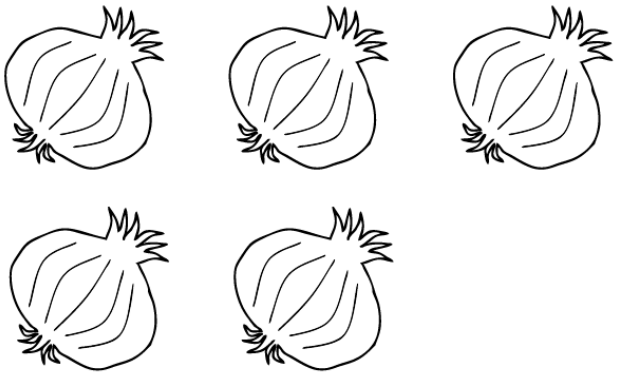

Circle $\frac{6}{7}$

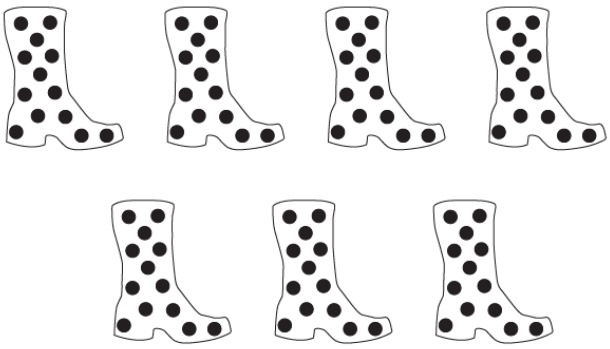

Circle $\frac{4}{6}$

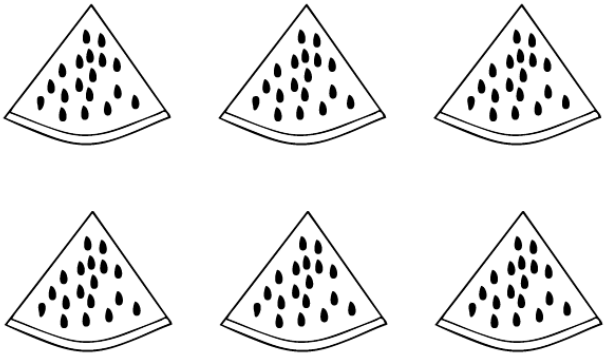

Circle $\frac{7}{8}$

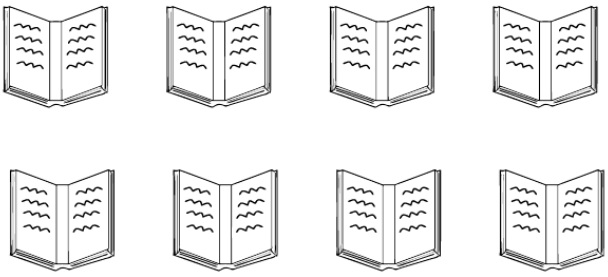

Circle $\frac{1}{4}$

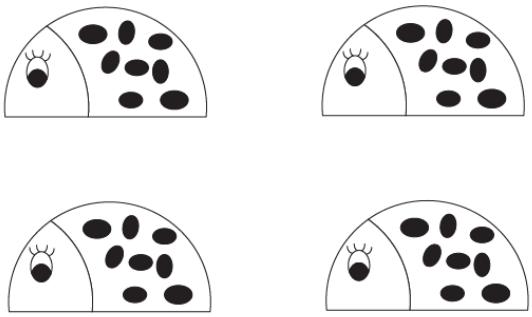