Fractions

Circle $\frac{2}{8}$

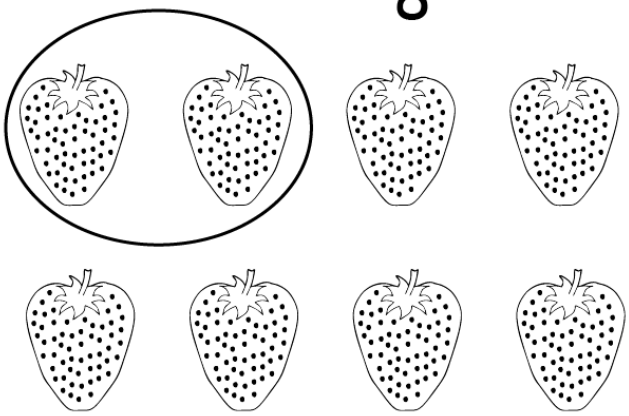

Circle $\frac{4}{5}$

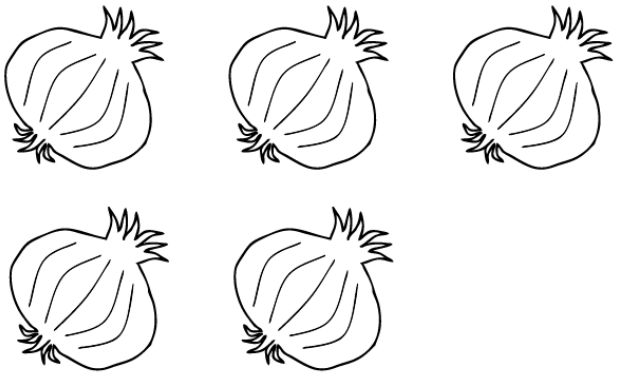

Circle $\frac{5}{7}$

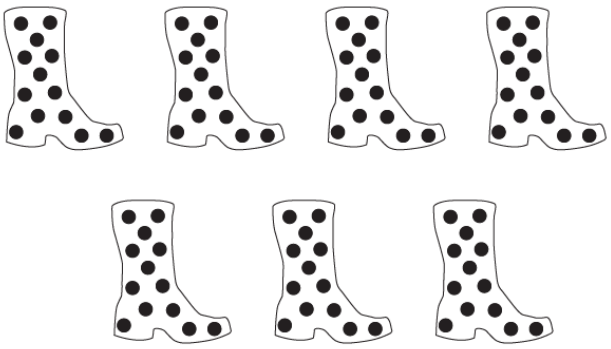

Circle $\frac{5}{6}$

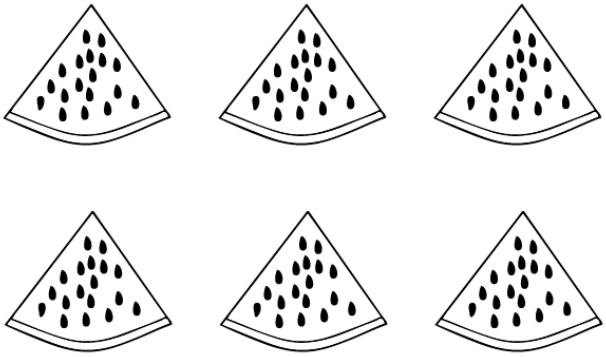

Circle $\frac{3}{8}$

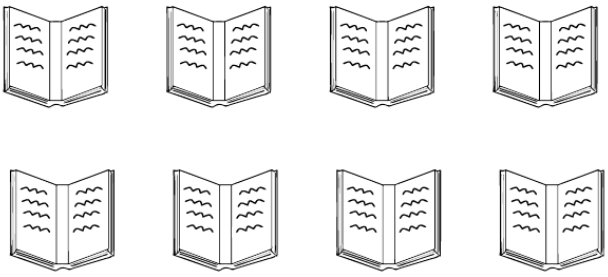

Circle $\frac{3}{4}$

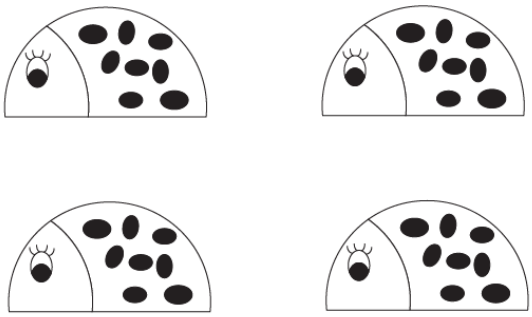