Addition

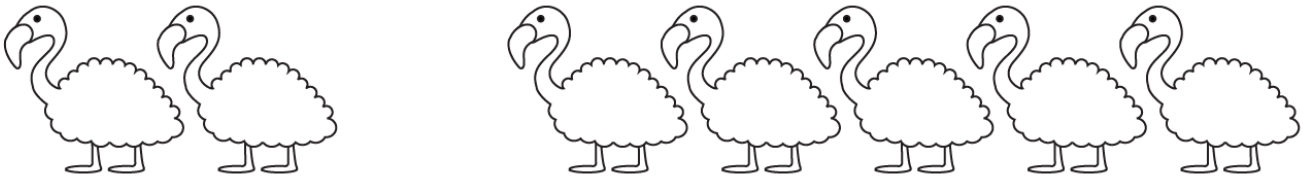

2 + 5 = ☐

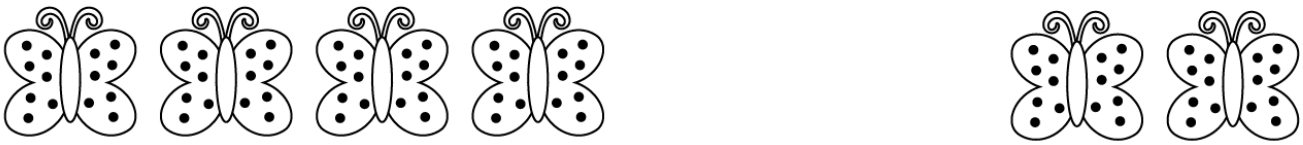

4 + 2 = ☐

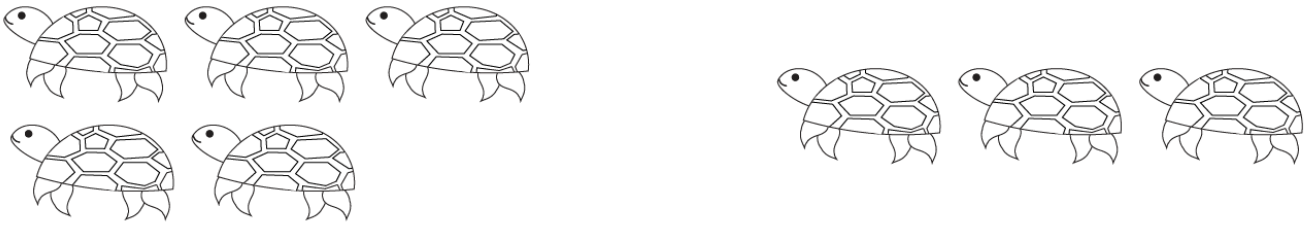

5 + 3 = ☐

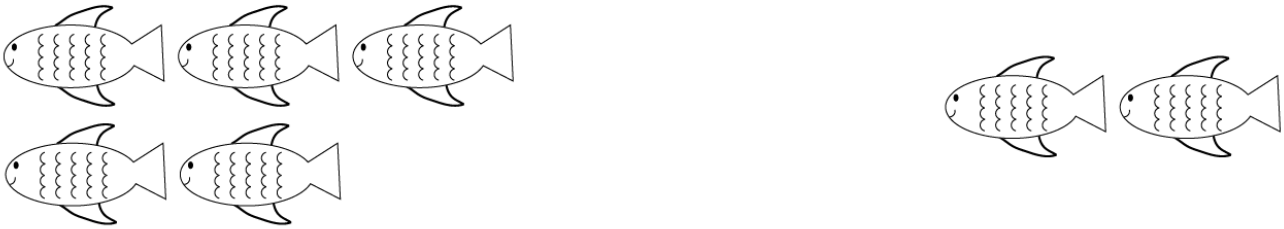

5 + 2 = ☐

Copyright © 2015 www.worksheetfun.com All rights reserved