Subtraction

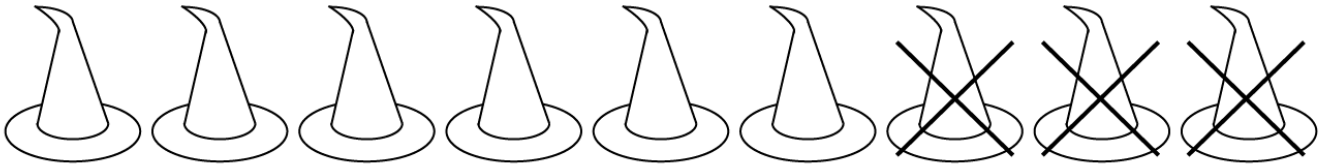

9 - 3 = ☐

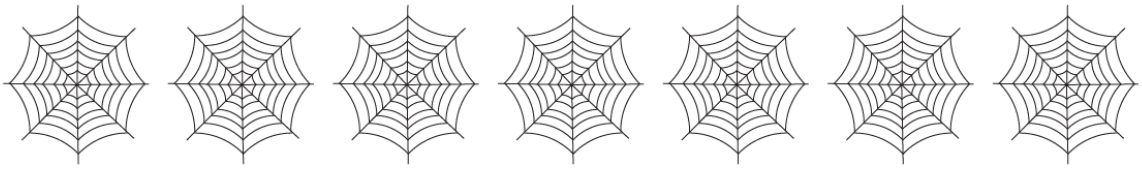

7 - 2 = ☐

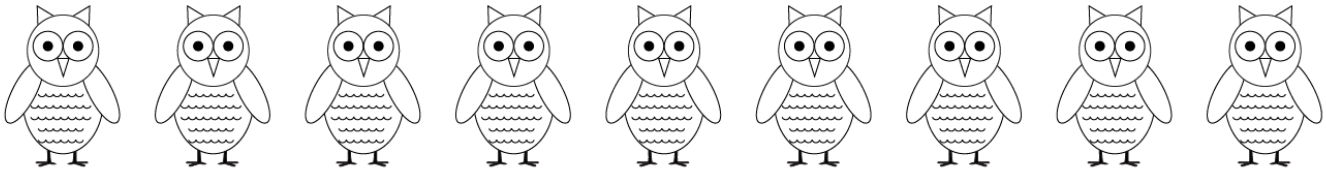

9 - 6 = ☐

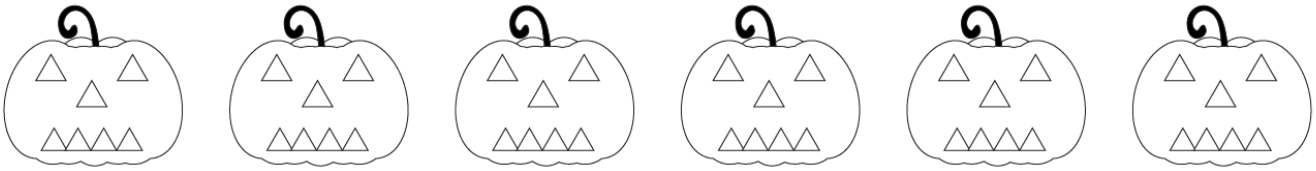

6 - 4 = ☐

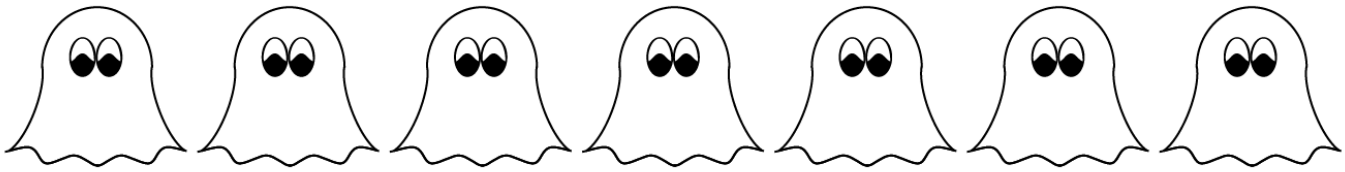

7 - 3 = ☐

Copyright © 2015 www.worksheetfun.com All rights reserved