Ways to make 5

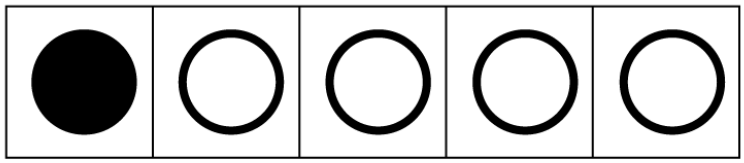

1 + 4 = 5

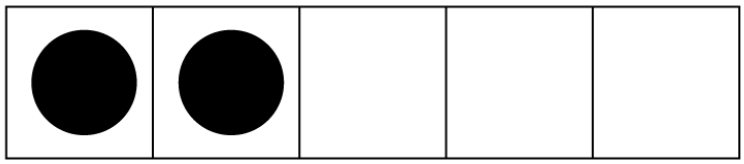

2 + ☐ = 5

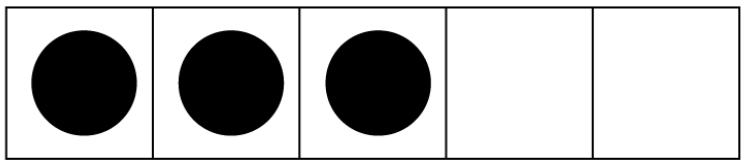

3 + ☐ = 5

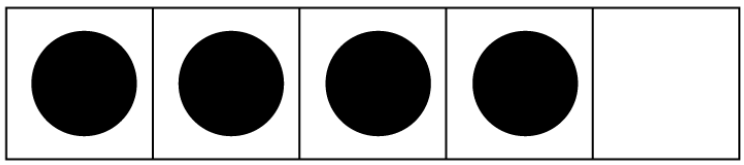

4 + ☐ = 5

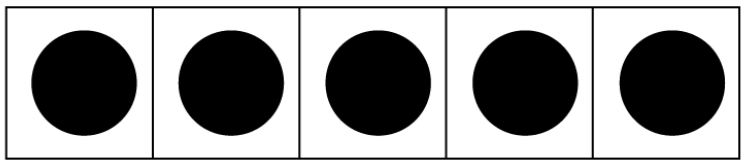

5 + ☐ = 5

Copyright © 2015 www.worksheetfun.com All rights reserved