Addition

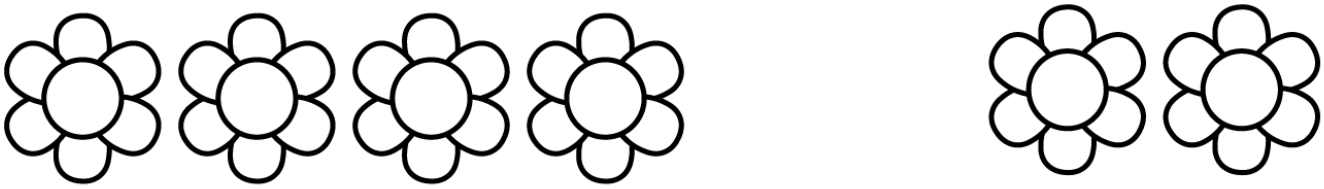

4 + 2 = ☐

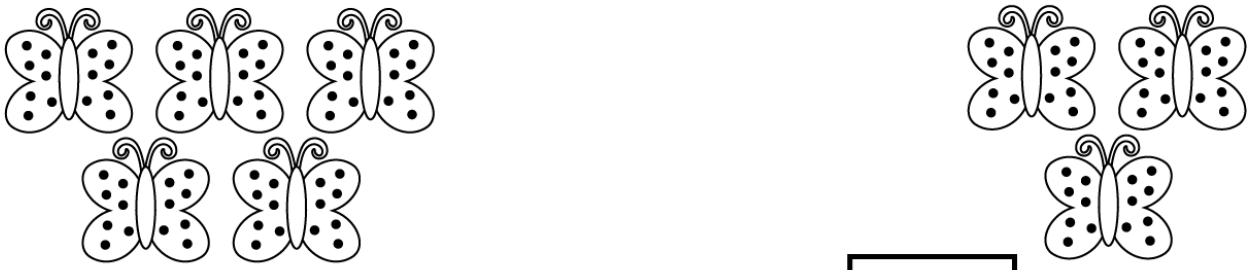

5 + 3 = ☐

Subtraction

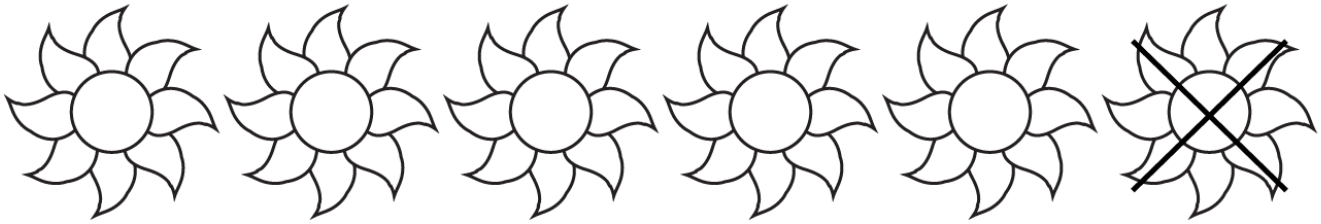

6 - 1 = ☐

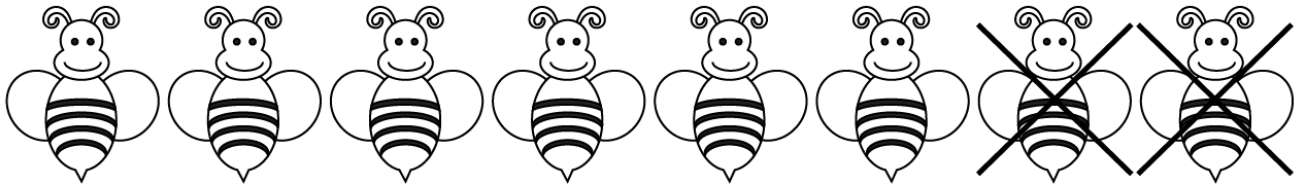

8 - 2 = ☐

Copyright © 2016 www.worksheetfun.com All rights reserved