Doubles

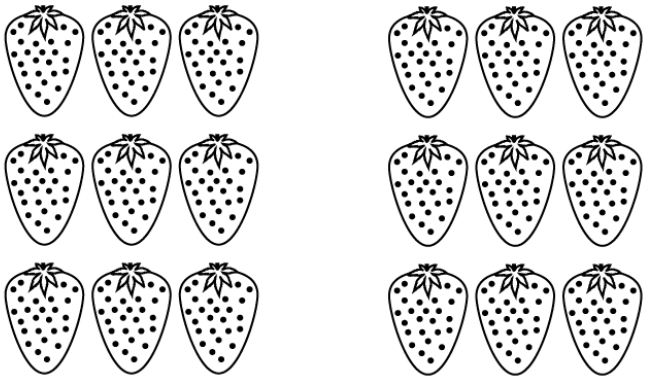

9 + 9 = ☐

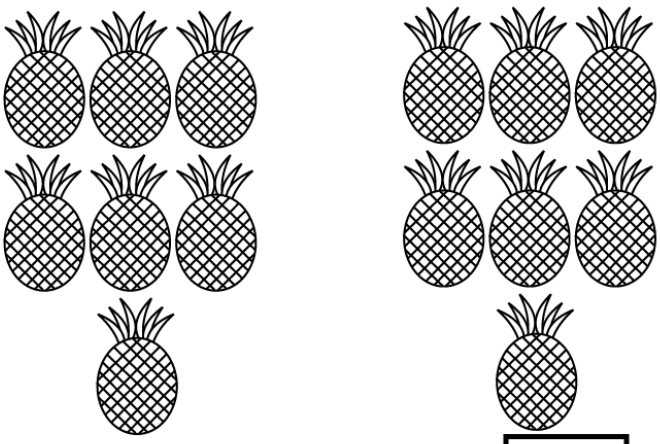

7 + 7 = ☐

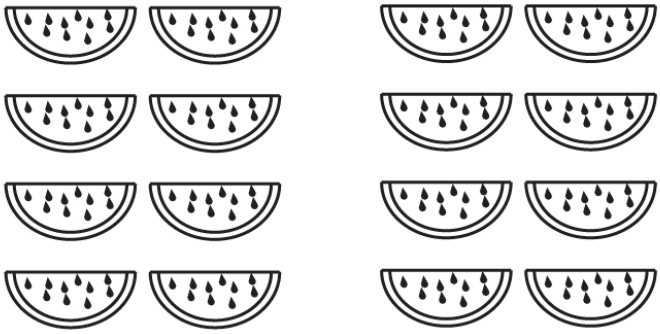

8 + 8 = ☐

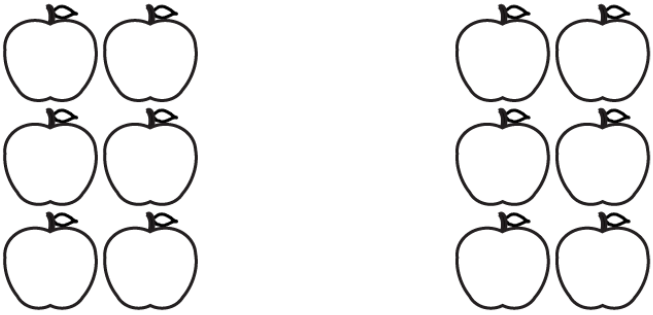

6 + 6 = ☐

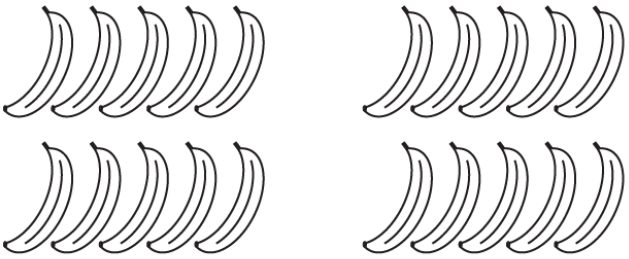

10 + 10 = ☐

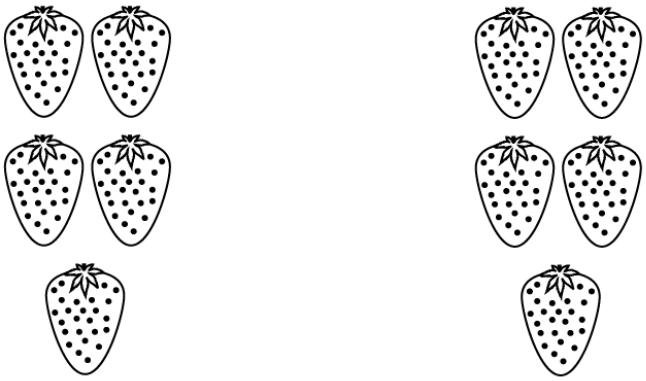

5 + 5 = ☐

Copyright © 2016 www.worksheetfun.com All rights reserved