Subtraction

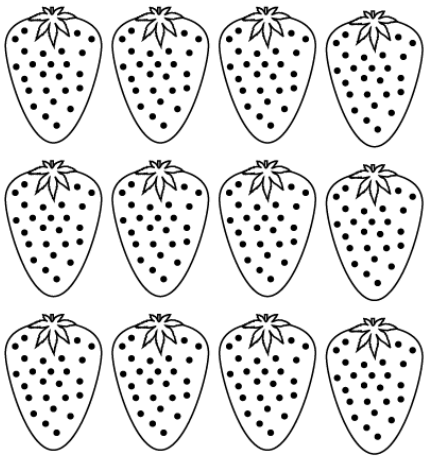

12 – 3 = ☐

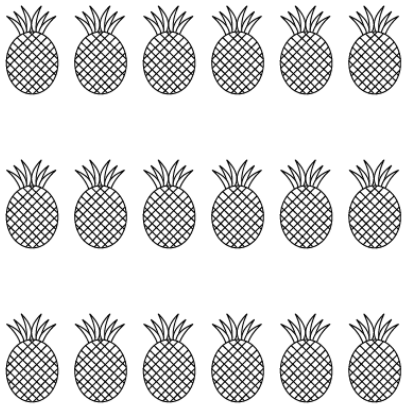

18 – 5 = ☐

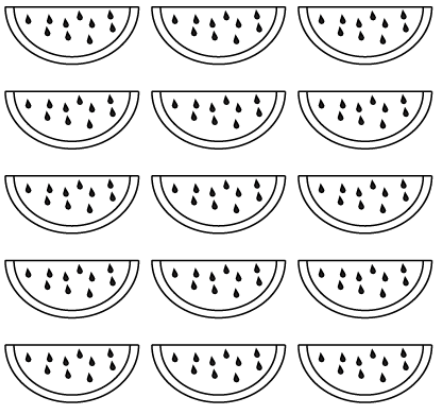

15 – 4 = ☐

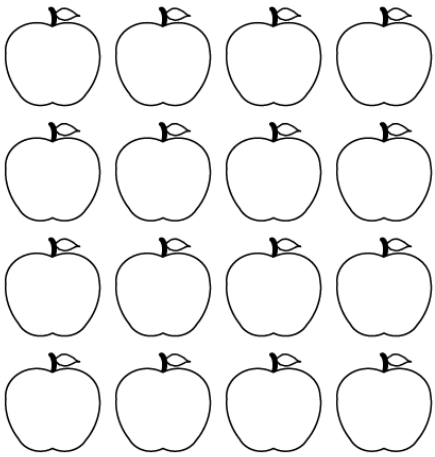

16 – 8 = ☐

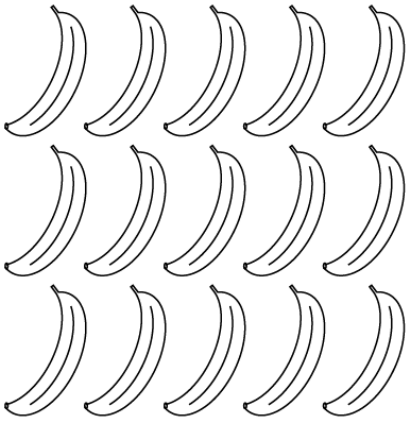

15 – 3 = ☐

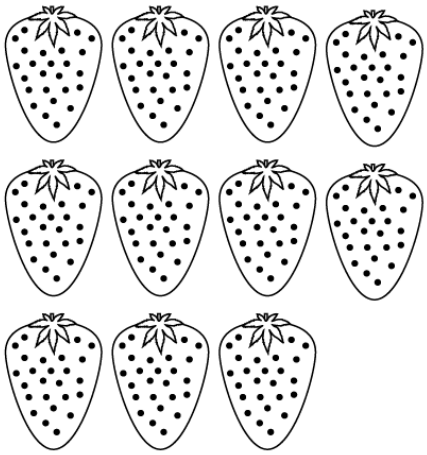

11 – 8 = ☐

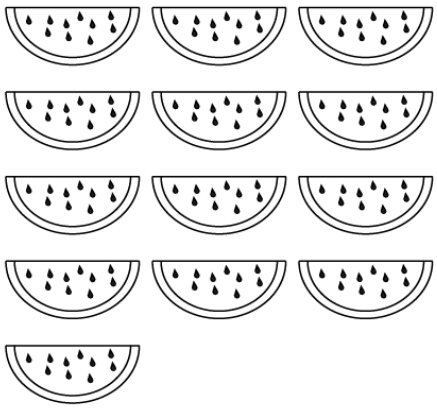

13 – 7 = ☐

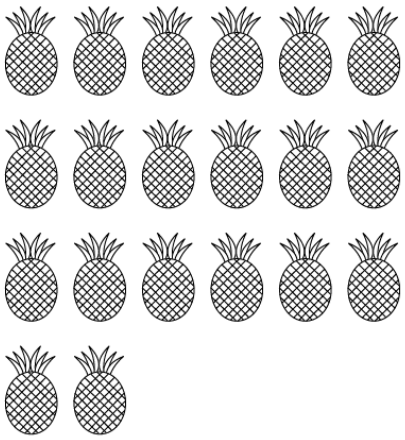

20 – 8 = ☐

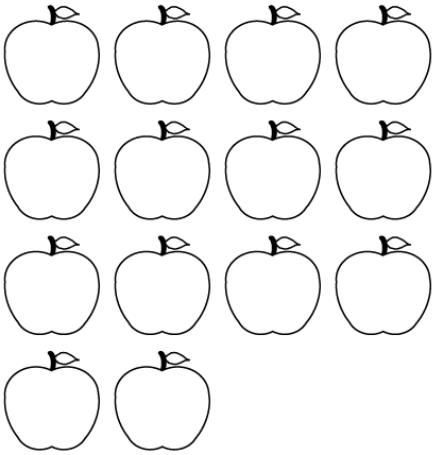

14 – 9 = ☐

Copyright © 2020 www.worksheetfun.com All rights reserved