Making 10

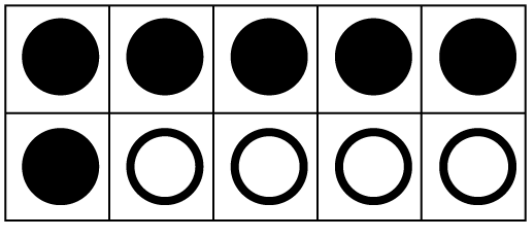

6 + ☐ = 10

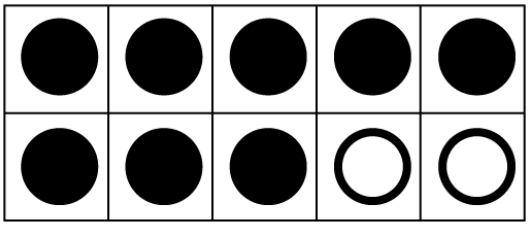

8 + ☐ = 10

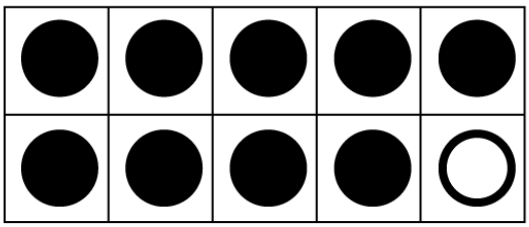

9 + ☐ = 10

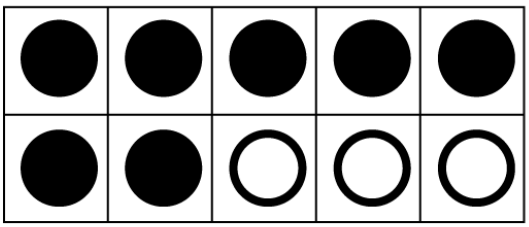

7 + ☐ = 10

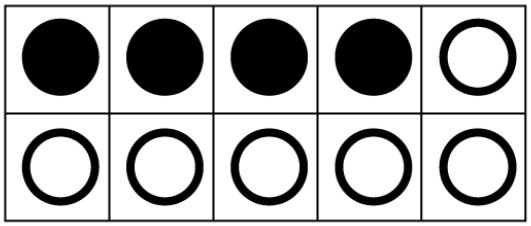

4 + ☐ = 10

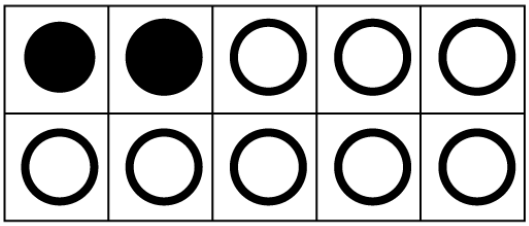

2 + ☐ = 10

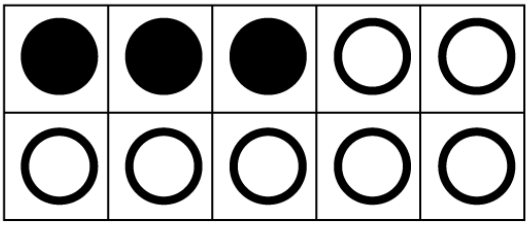

3 + ☐ = 10

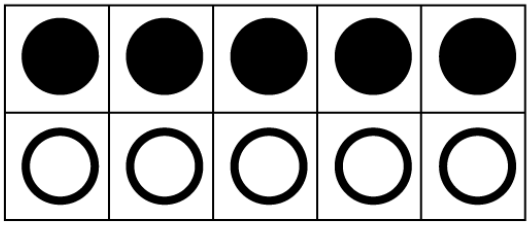

5 + ☐ = 10

Copyright © 2015 www.worksheetfun.com All rights reserved