Write each missing number.

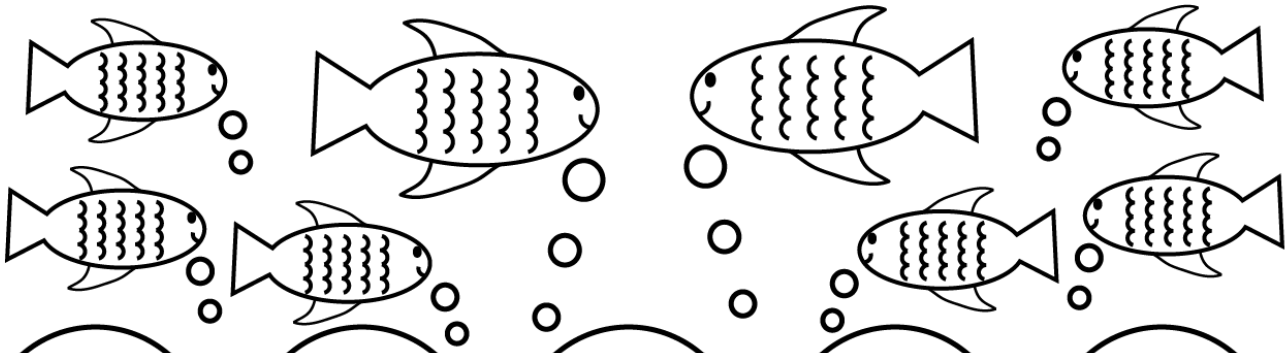

1		3		5
6		8		10
11		13		15
16		18		20

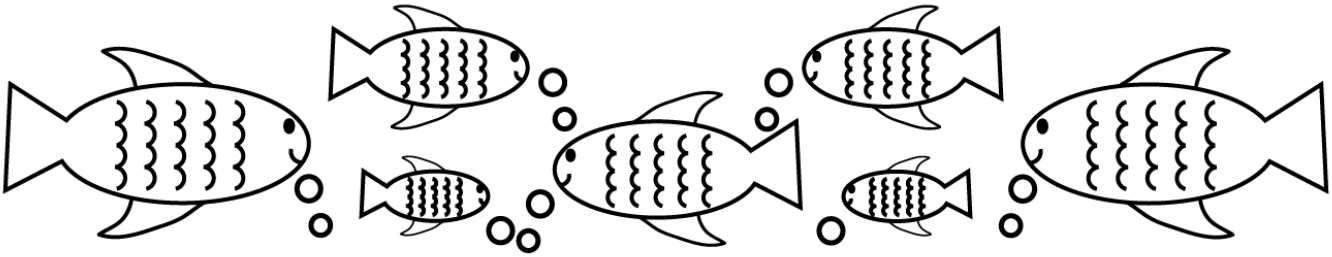

Copyright © 2015 www.worksheetfun.com All rights reserved