Write each missing number.

1		3		5		7	8		10
11		13		15		17		19	20
21		23		25		27	28		30
31		33		35		37		39	40
41		43		45		47	48		50
51		53		55		57		59	60
61		63		65		67	68		70
71		73		75		77		79	80
81		83		85		87	88		90
91		93		95		97		99	100

www.worksheetfun.com

Copyright ©2008 worksheetfun.com. All rights reserved