Addition

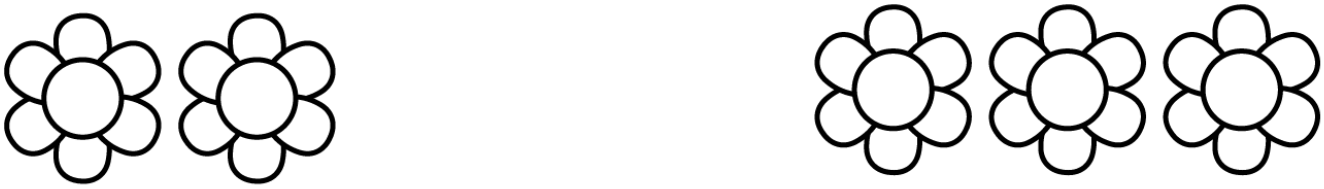

2 + 3 = ☐

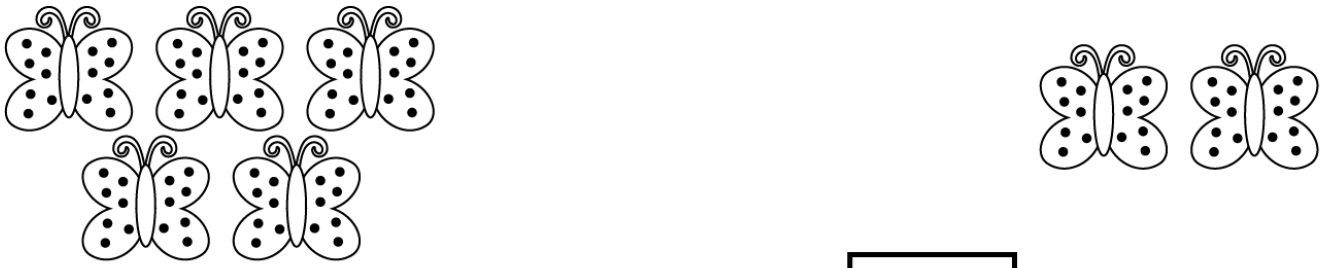

5 + 2 = ☐

Subtraction

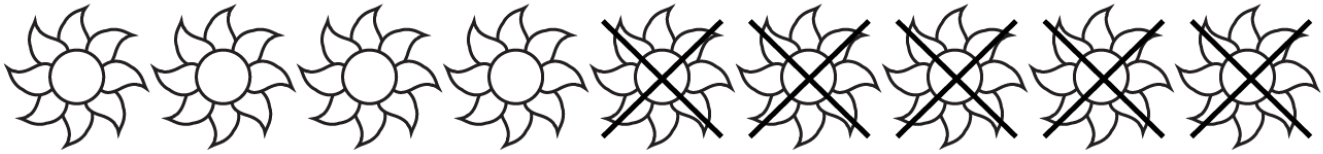

9 - 5 = ☐

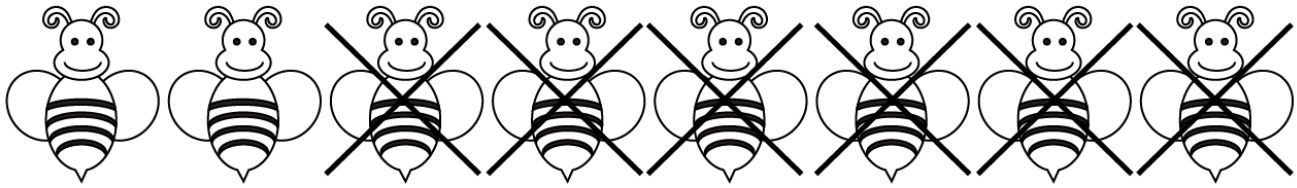

8 - 6 = ☐

Copyright © 2016 www.worksheetfun.com All rights reserved