Addition

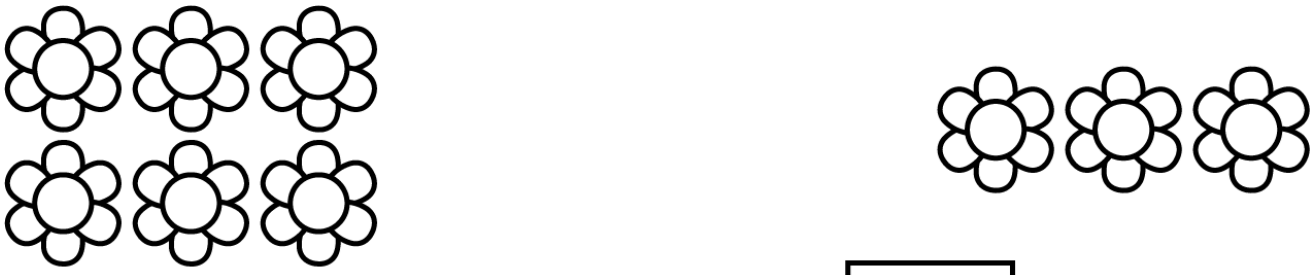

6 + 3 = ☐

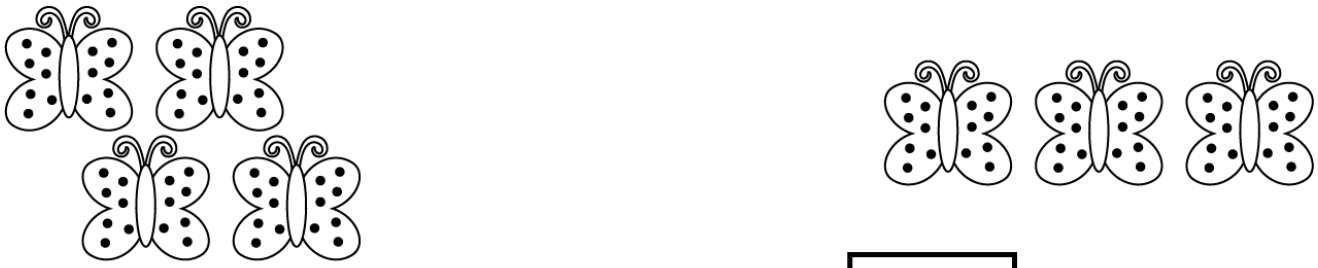

4 + 3 = ☐

Subtraction

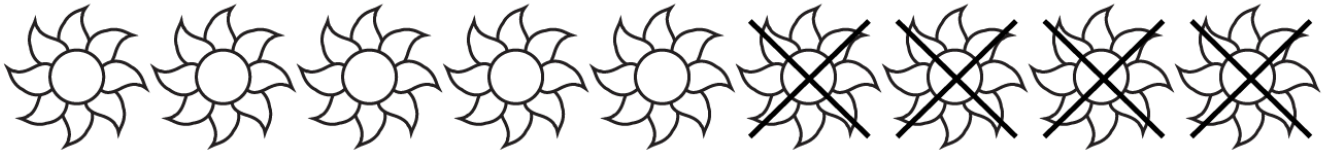

9 - 4 = ☐

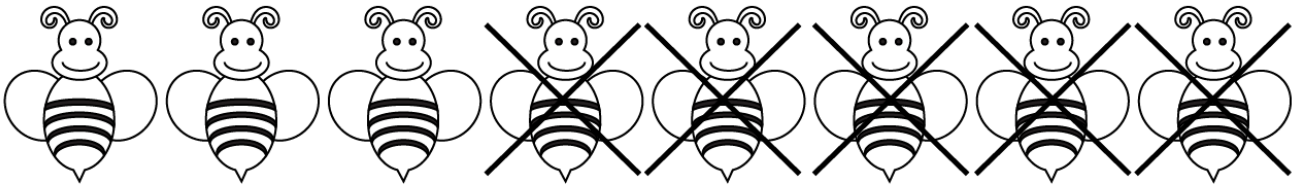

8 - 5 = ☐

Copyright © 2016 www.worksheetfun.com All rights reserved