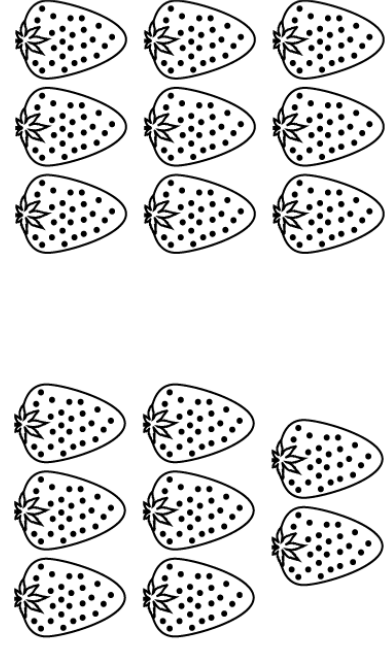



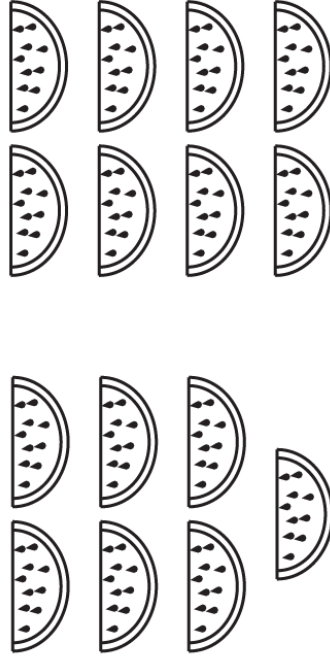
Doubles Plus One



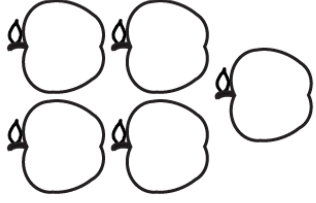
$$8 + 8 = \square$$




$$6 + 6 = \square$$



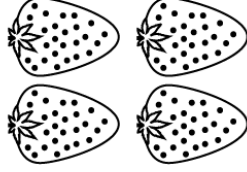
$$7 + 7 = \square$$



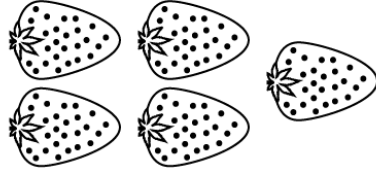
$$5 + 5 = \square$$



$$9 + 9 = \square$$



$$4 + 4 = \square$$



$$5 + 5 = \square$$