Subtraction

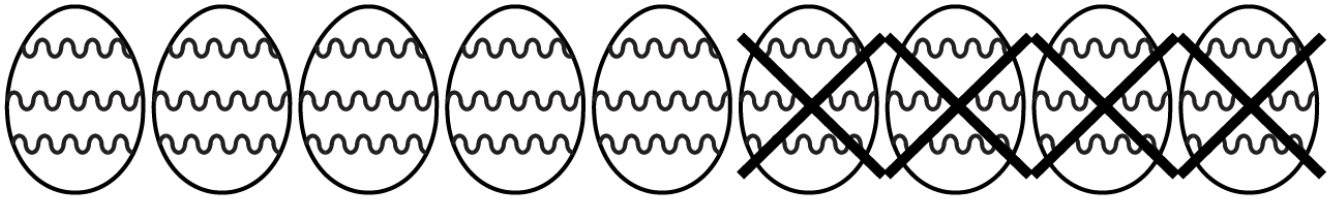

9 - 4 = ☐

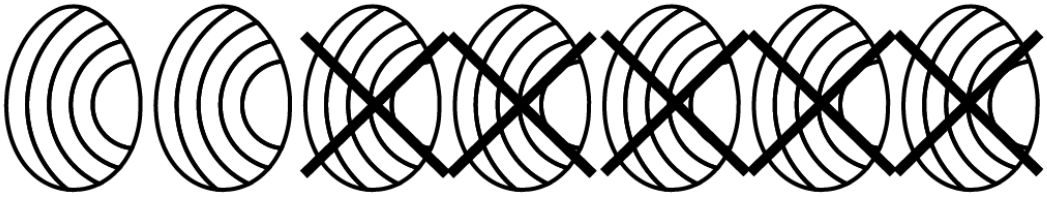

7 - 5 = ☐

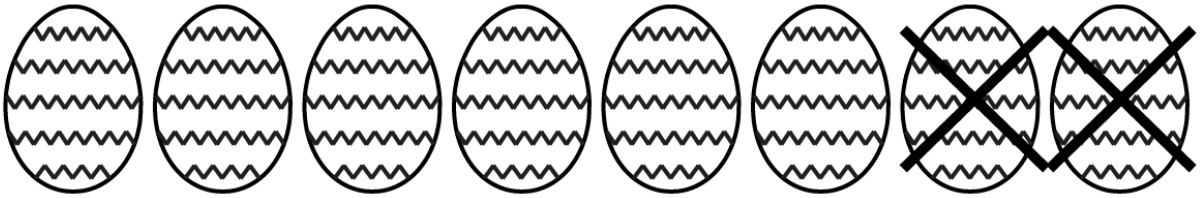

8 - 2 = ☐

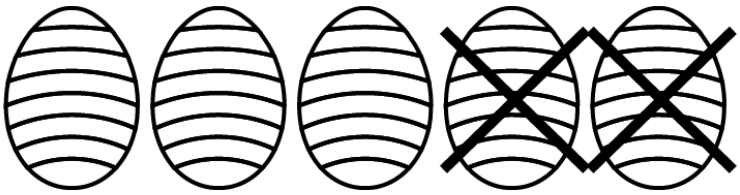

5 - 2 = ☐

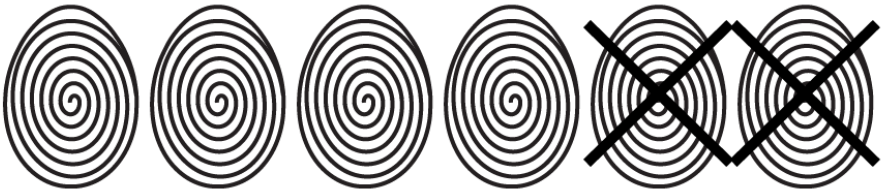

6 - 2 = ☐

Copyright © 2016 www.worksheetfun.com All rights reserved