Addition

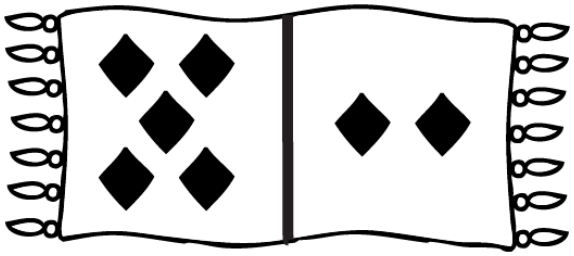

5 + 2 = ☐

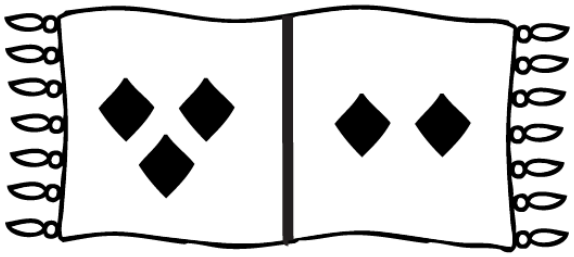

3 + 2 = ☐

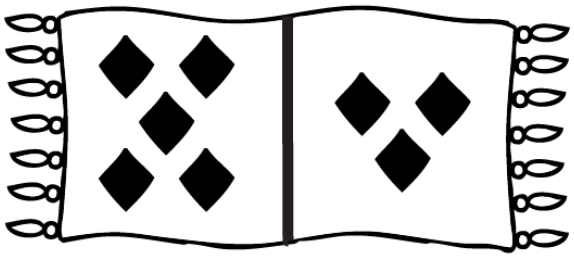

5 + 3 = ☐

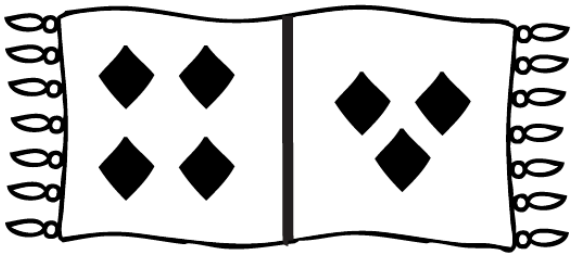

4 + 3 = ☐

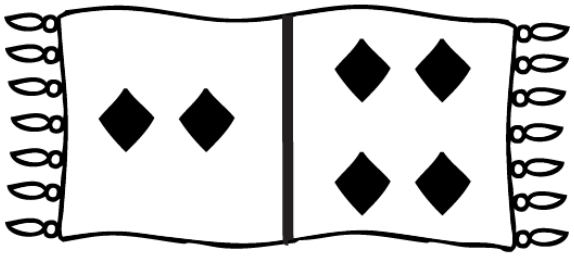

2 + 4 = ☐

Copyright © 2019 www.worksheetfun.com All rights reserved