Find the value of each shape.

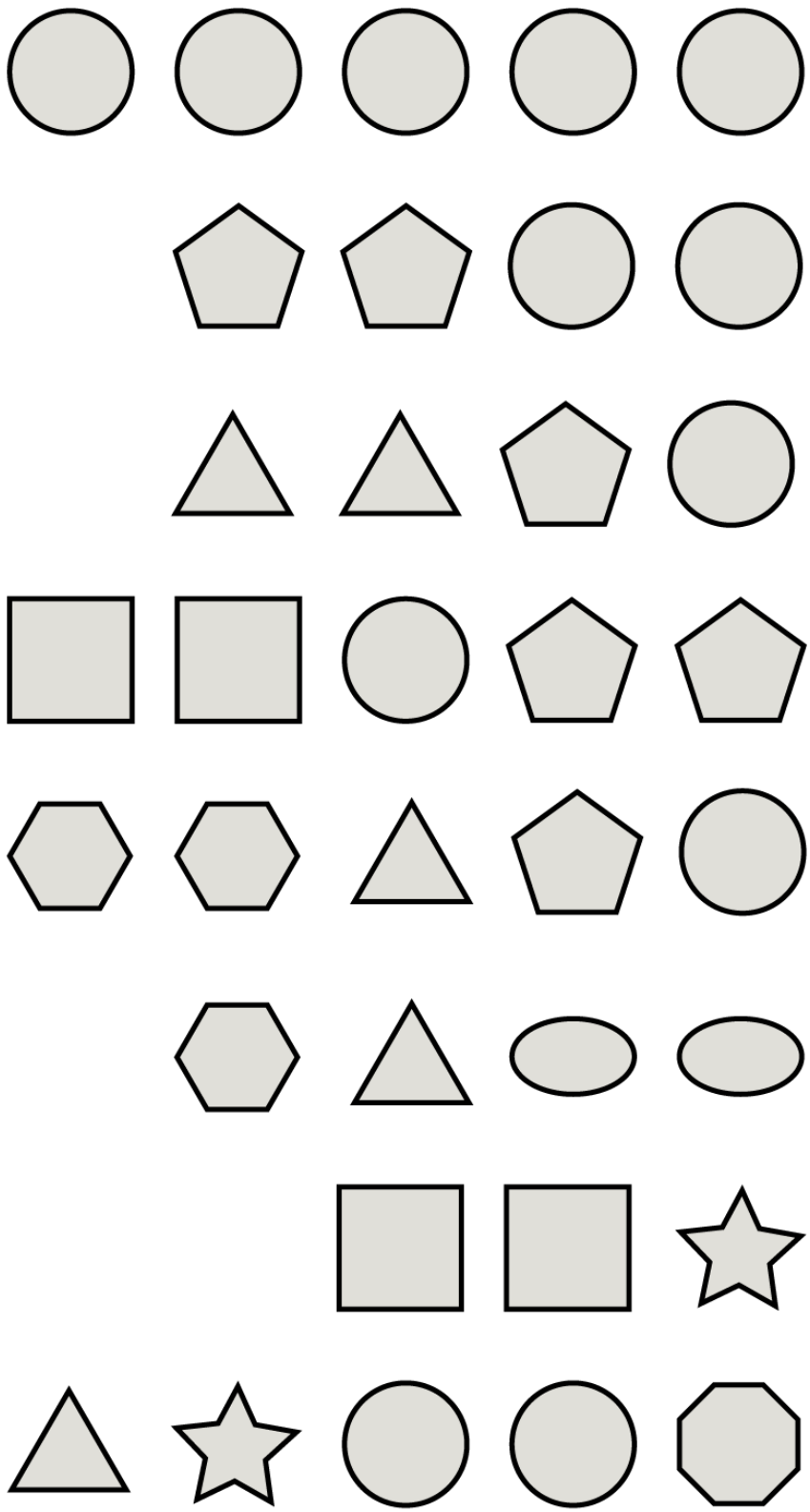

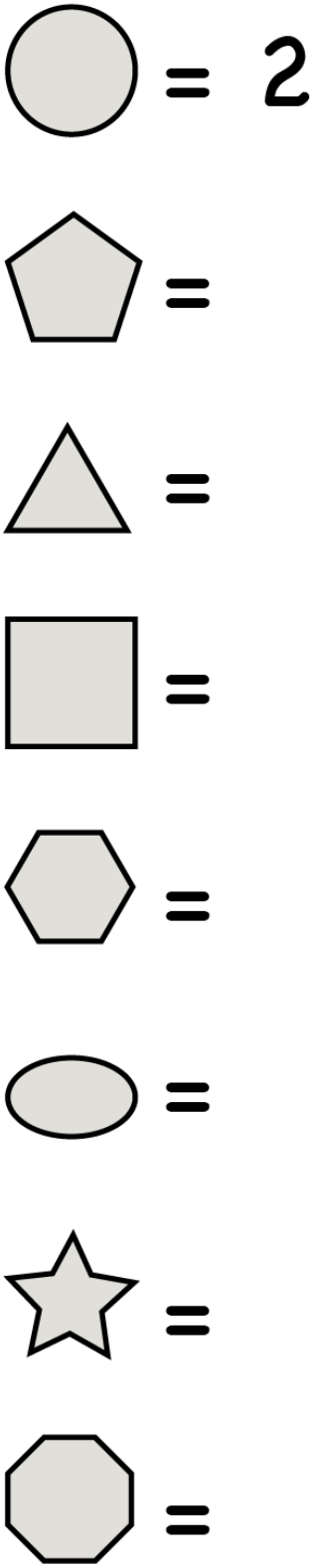

Copyright © 2019 www.worksheetfun.com All rights reserved